Compte avec nous

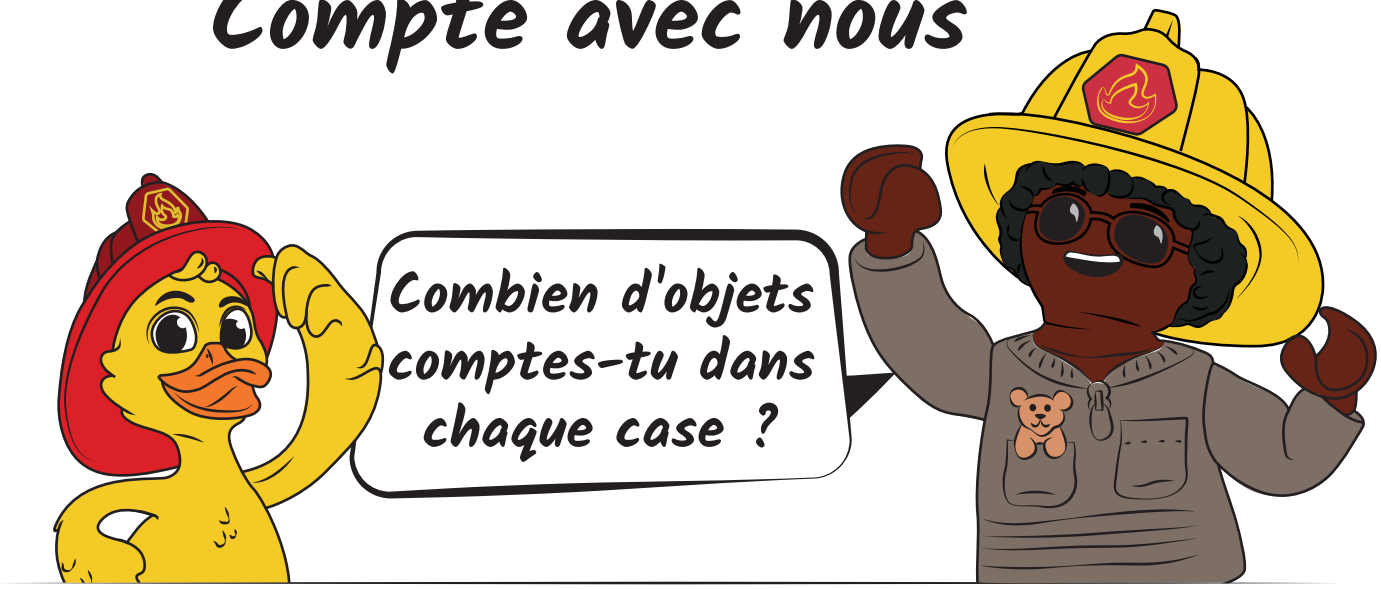

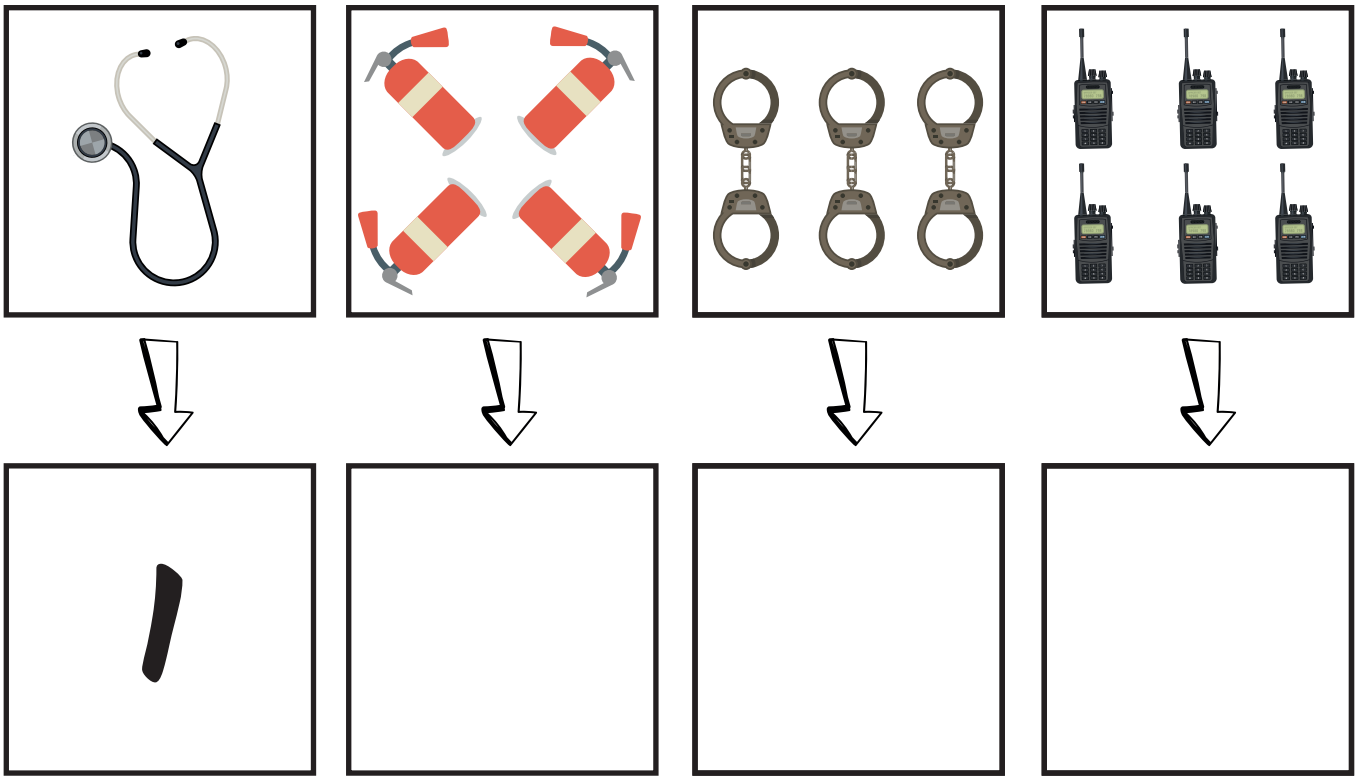

playmobil®

Exercices de précision

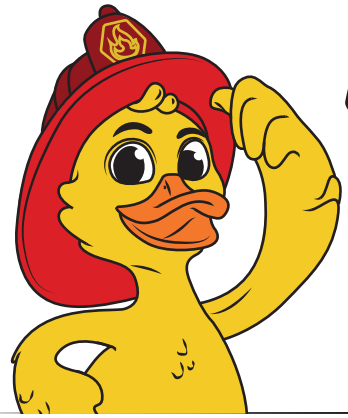

Trace les lignes

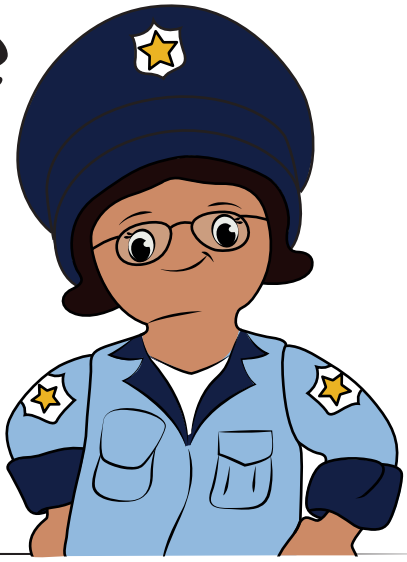

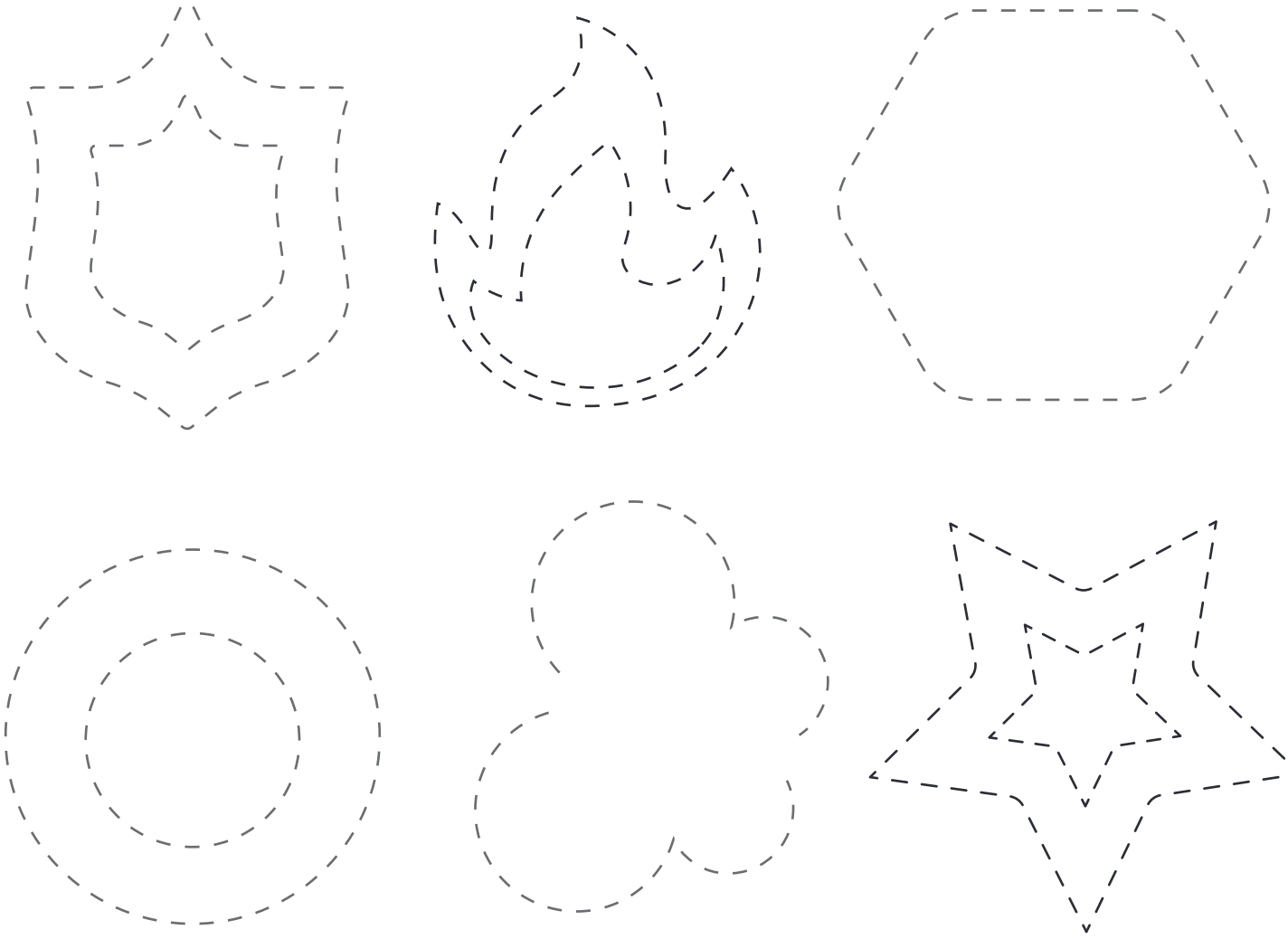

playmobil®