Count Together

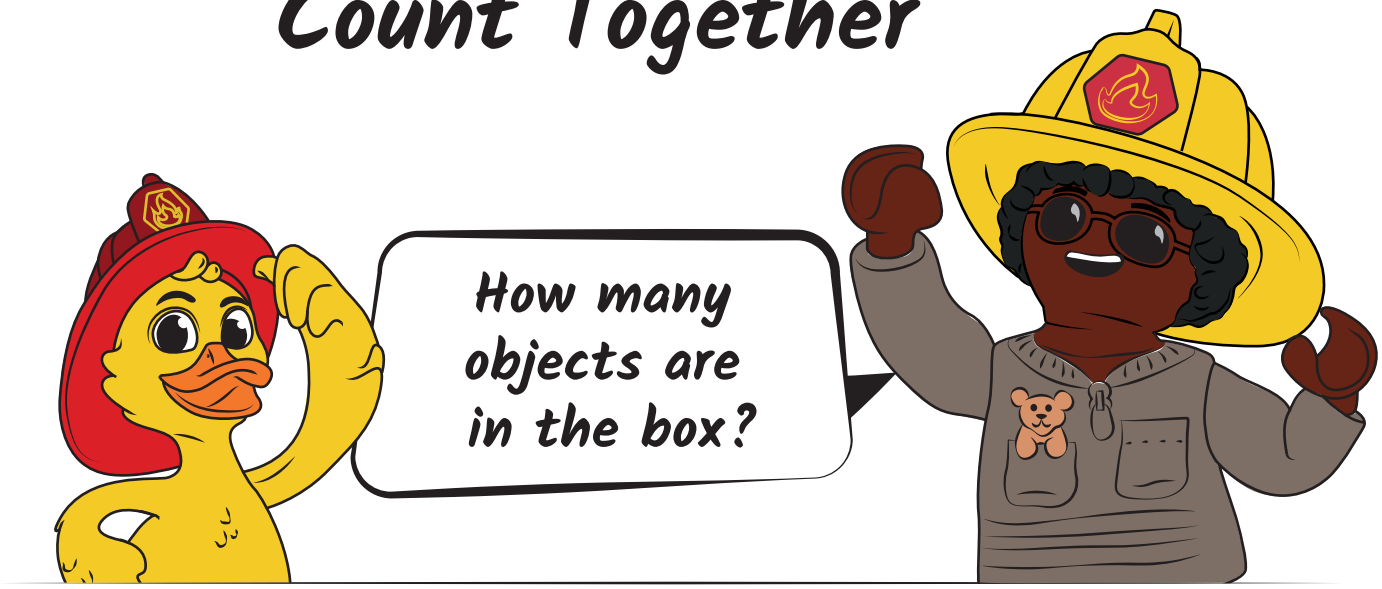

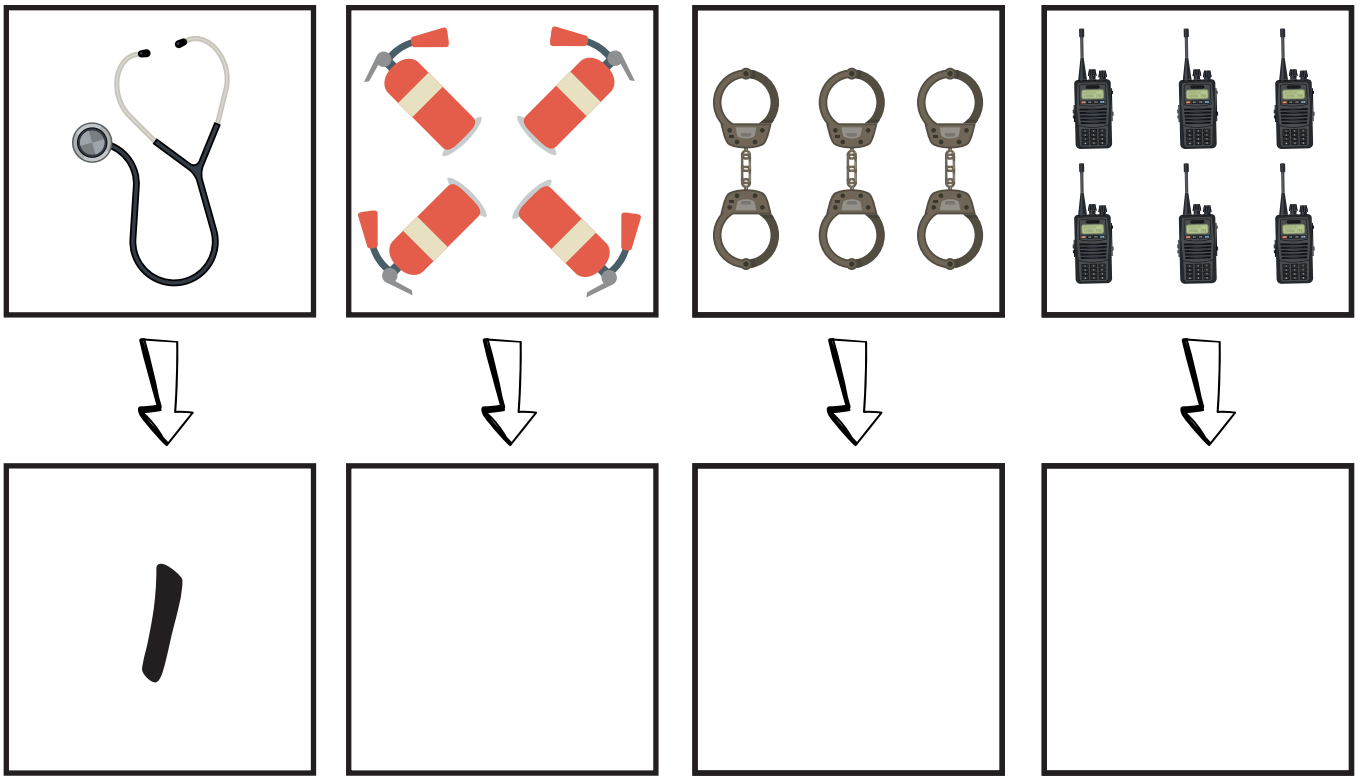

playmobil®

pen practice

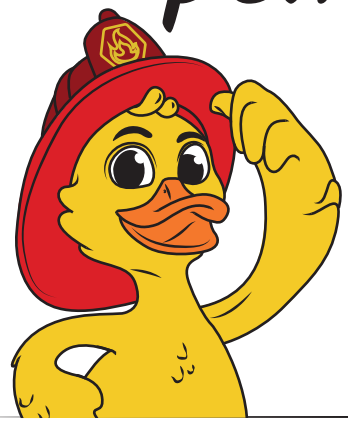

Trace the dotted lines

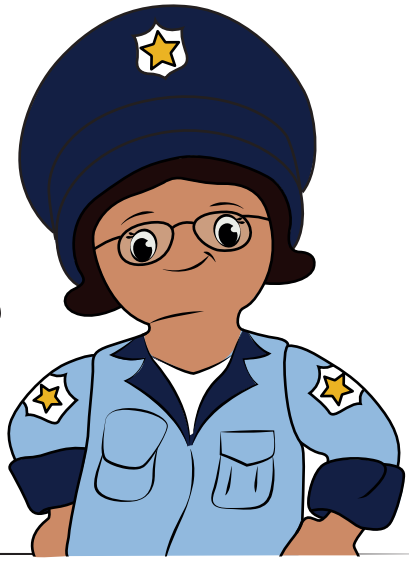

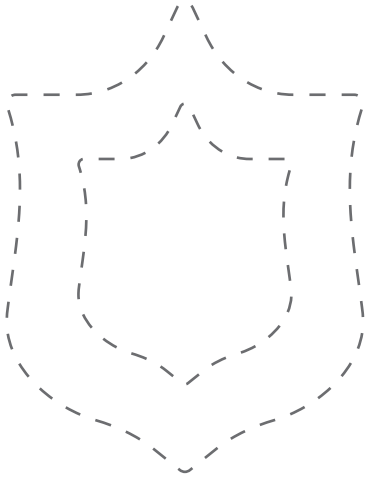

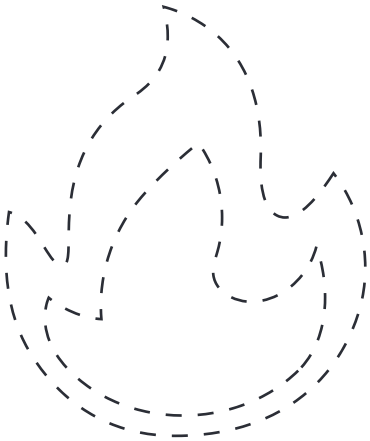

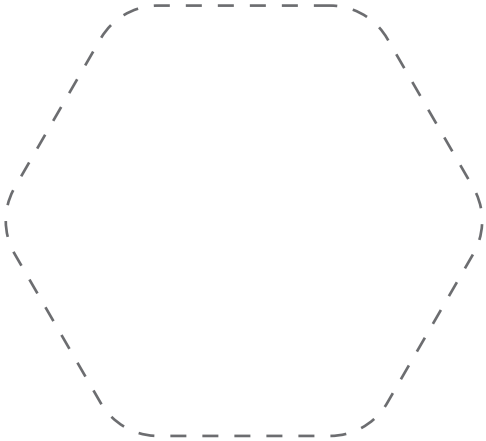

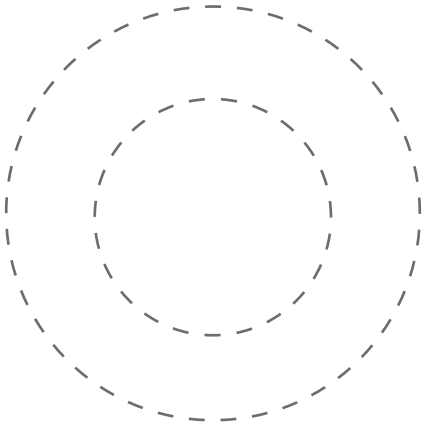

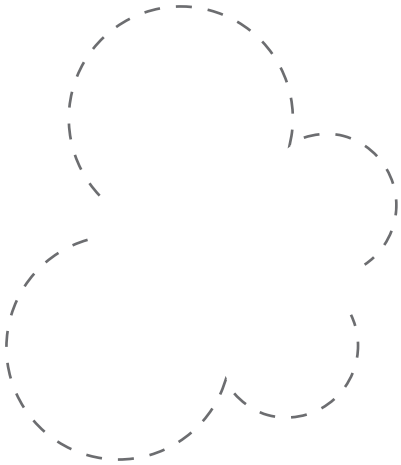

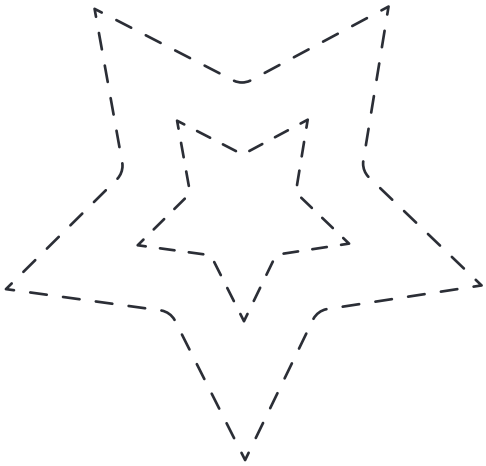

playmobil®